## #1

ID: ee846db7

A store sells two different-sized containers of a certain Greek yogurt. The store's sales of this Greek yogurt totaled $1{,}277.94$ dollars last month. The equation $5.48x + 7.30y = 1{,}277.94$ represents this situation, where $x$ is the number of smaller containers sold and $y$ is the number of larger containers sold. According to the equation, which of the following represents the price, in dollars, of each smaller container?

A) $5.48$

B) $7.30y$

C) $7.30$

D) $5.48x$

## #2

ID: 5b8a8475

Line $k$ is defined by $y = 3x + 15$. Line $j$ is perpendicular to line $k$ in the *xy*-plane. What is the slope of line $j$?

A) $-\frac{1}{3}$

B) $-\frac{1}{12}$

C) $-\frac{1}{18}$

D) $-\frac{1}{45}$

## #3

ID: b52e5b6f

A mixture consisting of only vitamin D and calcium has a total mass of $150$ grams. The mass of vitamin D in the mixture is $50$ grams. What is the mass, in grams, of calcium in the mixture?

A) $200$

B) $150$

C) $100$

D) $50$

## #4

ID: 83f2c3bf

$$y = x + 4$$

Which table gives three values of $x$ and their corresponding values of $y$ for the given equation?

A)

| $x$ | $y$ |
|---|---|
| 0 | 4 |
| 1 | 5 |
| 2 | 6 |

B)

| $x$ | $y$ |
|---|---|
| 0 | 6 |
| 1 | 5 |
| 2 | 4 |

C)

| $x$ | $y$ |
|---|---|
| 0 | 2 |
| 1 | 1 |
| 2 | 0 |

D)

| $x$ | $y$ |
|---|---|
| 0 | 0 |
| 1 | 1 |
| 2 | 2 |

## #5

ID: b23bba4c

$$3a + 4b = 25$$

A shipping company charged a customer $25 to ship some small boxes and some large boxes. The equation above represents the relationship between a, the number of small boxes, and b, the number of large boxes, the customer had shipped. If the customer had 3 small boxes shipped, how many large boxes were shipped?

A) 3

B) 4

C) 5

D) 6

## #6

ID: 24854644

What is the equation of the line that passes through the point $(0, 5)$ and is parallel to the graph of $y = 7x + 4$ in the *xy*-plane?

A) $y = 5x$

B) $y = 7x + 5$

C) $y = 7x$

D) $y = 5x + 7$

## #7

ID: 87322577

$x + y = 75$

The equation above relates the number of minutes, x, Maria spends running each day and the number of minutes, y, she spends biking each day. In the equation, what does the number 75 represent?

A) The number of minutes spent running each day

B) The number of minutes spent biking each day

C) The total number of minutes spent running and biking each day

D) The number of minutes spent biking for each minute spent running

## #8

ID: ebf8d2b7

A machine makes large boxes or small boxes, one at a time, for a total of $700$ minutes each day. It takes the machine $10$ minutes to make a large box or $5$ minutes to make a small box. Which equation represents the possible number of large boxes, $x$, and small boxes, $y$, the machine can make each day?

A) $5x + 10y = 700$

B) $10x + 5y = 700$

C) $(x + y)(10 + 5) = 700$

D) $(10 + x)(5 + y) = 700$

## #9

ID: 6fa1dc0f

Line $r$ in the *xy*-plane has a slope of $4$ and passes through the point $(0, 6)$. Which equation defines line $r$?

A) $y = -6x + 4$

B) $y = 6x + 4$

C) $y = 4x - 6$

D) $y = 4x + 6$

## #10

ID: c6b151d4

A total of $364$ paper straws of equal length were used to construct two types of polygons: triangles and rectangles. The triangles and rectangles were constructed so that no two polygons had a common side. The equation $3x + 4y = 364$ represents this situation, where $x$ is the number of triangles constructed and $y$ is the number of rectangles constructed. What is the best interpretation of $(x, y) = (24, 73)$ in this context?

A) If $24$ triangles were constructed, then $73$ rectangles were constructed.

B) If $24$ triangles were constructed, then $73$ paper straws were used.

C) If $73$ triangles were constructed, then $24$ rectangles were constructed.

D) If $73$ triangles were constructed, then $24$ paper straws were used.

## #11

ID: 8c98c834

The equation $y = 0.1x$ models the relationship between the number of different pieces of music a certain pianist practices, y, during an x-minute practice session. How many pieces did the pianist practice if the session lasted 30 minutes?

A) 1

B) 3

C) 10

D) 30

## #12

ID: b2845d88

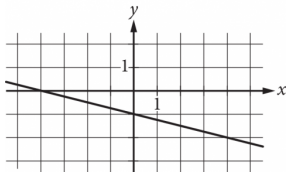


Which of the following is an equation of the graph shown in the xy-plane above?

A) $y = -\frac{1}{4}x - 1$

B) $y = -x - 4$

C) $y = -x - \frac{1}{4}$

D) $y = -4x - 1$

## #13

ID: b450ab03

An employee at a restaurant prepares sandwiches and salads. It takes the employee $1.5$ minutes to prepare a sandwich and $1.9$ minutes to prepare a salad. The employee spends a total of $46.1$ minutes preparing $x$ sandwiches and $y$ salads. Which equation represents this situation?

A) $1.9x + 1.5y = 46.1$

B) $1.5x + 1.9y = 46.1$

C) $x + y = 46.1$

D) $30.7x + 24.3y = 46.1$

## #14

ID: db0107df

The *y*-intercept of the graph of $12x + 2y = 18$ in the *xy*-plane is $(0, y)$. What is the value of $y$?

## #15

ID: b8fa27db

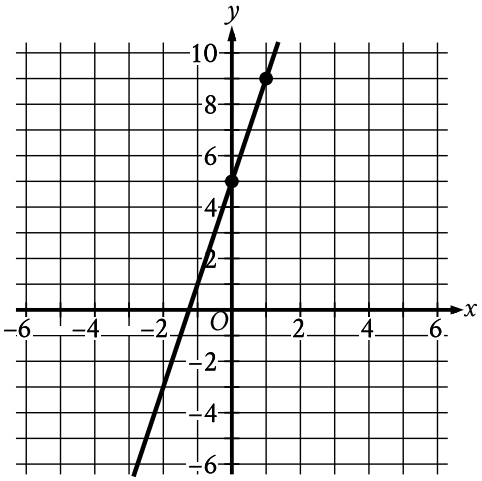


Line $j$ is shown in the *xy*-plane. Line $k$ (not shown) is parallel to line $j$. What is the slope of line $k$?

## #16

ID: 8368afd1

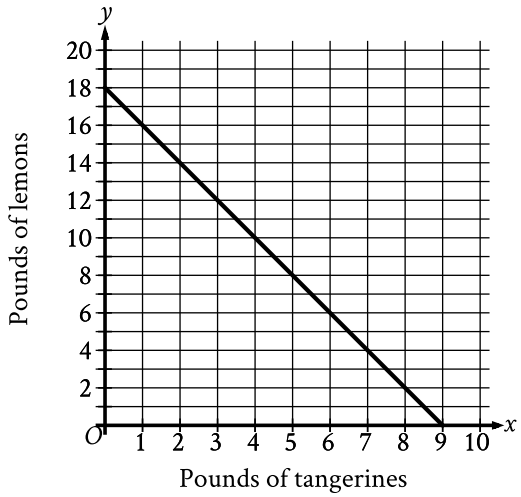


The graph shows the possible combinations of the number of pounds of tangerines and lemons that could be purchased for $\$18$ at a certain store. If Melvin purchased lemons and $4$ pounds of tangerines for a total of $\$18$, how many pounds of lemons did he purchase?

A) $7$

B) $10$

C) $14$

D) $16$

## #17

ID: 8adf1335

A city's total expense budget for one year was x million dollars. The city budgeted y million dollars for departmental expenses and 201 million dollars for all other expenses. Which of the following represents the relationship between x and y in this context?

A) $x + y = 201$

B) $x - y = 201$

C) $2x - y = 201$

D) $y - x = 201$

## #18

ID: e7343559

$$y = -4x + 40$$

Which table gives three values of $x$ and their corresponding values of $y$ for the given equation?

A)

| $x$ | $y$ |
|---|---|
| 0 | 0 |
| 1 | -4 |
| 2 | -8 |

B)

| $x$ | $y$ |
|---|---|
| 0 | 40 |
| 1 | 44 |
| 2 | 48 |

C)

| $x$ | $y$ |
|---|---|
| 0 | 40 |
| 1 | 36 |
| 2 | 32 |

D)

| $x$ | $y$ |
|---|---|
| 0 | 0 |
| 1 | 4 |
| 2 | 8 |

## #19

ID: d1042cf8

A food truck buys forks for $\$0.04$ each and plates for $\$0.48$ each. The total cost of $x$ forks and $y$ plates is $\$661.76$. Which equation represents this situation?

A) $0.48x - 0.04y = 661.76$

B) $0.04x - 0.48y = 661.76$

C) $0.48x + 0.04y = 661.76$

D) $0.04x + 0.48y = 661.76$

## #20

ID: dd797fe2

$4x + 3y = 24$

Mario purchased 4 binders that cost x dollars each and 3 notebooks that cost y dollars each. If the given equation represents this situation, which of the following is the best interpretation of 24 in this context?

A) The total cost, in dollars, for all binders purchased

B) The total cost, in dollars, for all notebooks purchased

C) The total cost, in dollars, for all binders and notebooks purchased

D) The difference in the total cost, in dollars, between the number of binders and notebooks purchased

## #21

ID: 789975b7

A gardener buys two kinds of fertilizer. Fertilizer A contains 60% filler materials by weight and Fertilizer B contains 40% filler materials by weight. Together, the fertilizers bought by the gardener contain a total of 240 pounds of filler materials. Which equation models this relationship, where x is the number of pounds of Fertilizer A and y is the number of pounds of Fertilizer B?

A) $0.4x + 0.6y = 240$

B) $0.6x + 0.4y = 240$

C) $40x + 60y = 240$

D) $60x + 40y = 240$

## #22

ID: 2554b413

In the xy-plane, a line has a slope of 6 and passes through the point $(0, 8)$. Which of the following is an equation of this line?

A) $y = 6x + 8$

B) $y = 6x + 48$

C) $y = 8x + 6$

D) $y = 8x + 48$

## #23

ID: 52a8ef85

The equation $40x + 20y = 160$ represents the number of sweaters, $x$, and number of shirts, $y$, that Yesenia purchased for $\$ 160$. If Yesenia purchased $2$ sweaters, how many shirts did she purchase?

A) $3$

B) $4$

C) $8$

D) $40$

## #24

ID: ba79f10f

| $x$ | $y$ |
|---|---|
| 0 | 18 |
| 1 | 13 |
| 2 | 8 |

The table shows three values of $x$ and their corresponding values of $y$. There is a linear relationship between $x$ and $y$. Which of the following equations represents this relationship?

A) $y = 18x + 13$

B) $y = 18x + 18$

C) $y = -5x + 13$

D) $y = -5x + 18$

## #25

ID: dfa45424

Tony spends $80 per month on public transportation. A 10-ride pass costs $12.50, and a single-ride pass costs $1.50. If g represents the number of 10-ride passes Tony buys in a month and t represents the number of single-ride passes Tony buys in a month, which of the following equations best represents the relationship between g and t ?

A) $g + t = 80$

B) $g + t = 1.50 + 12.50$

C) $1.50g + 12.50t = 80$

D) $12.50g + 1.50t = 80$

## #26

ID: 520e6f5b

Characteristics for Rock Types

| Rock type | Weight per volume ($lb/ft^3$) | Cost per pound |
|---|---|---|
| Basalt | 180 | $0.18 |
| Granite | 165 | $0.09 |
| Limestone | 120 | $0.03 |
| Sandstone | 135 | $0.22 |

A city is planning to build a rock retaining wall, a monument, and a garden in a park. The table above shows four rock types that will be considered for use in the project. Also shown for each rock type is its weight per volume, in pounds per cubic foot ($lb/ft^3$), and the cost per pound, in dollars. The equation $0.03(120w) + 0.18(180z) + 3385.80 = 7576.20$ gives the total cost, in dollars, of the rocks used in the project in terms of the number of $ft^3$ of limestone, w, and the number of $ft^3$ of basalt, z. All four rock types are used in the project. Which of the following is the best interpretation of 3,385.80 in this context?

A) The cost of the granite and sandstone needed for the project

B) The cost of the basalt and limestone needed for the project

C) The cost of the basalt needed for the project

D) The cost of the sandstone needed for the project

## #27

ID: 6a12efbb

The equation $46 = 2x + 2y$ gives the perimeter of a rectangular rug that has length $x$, in feet, and width $y$, in feet. The width of the rug is $8$ feet. What is the length, in feet, of the rug?

## #28

ID: 10c448d6

A line in the *xy*-plane has a slope of $\frac{1}{9}$ and passes through the point $(0, 14)$. Which equation represents this line?

A) $y = -\frac{1}{9}x - 14$

B) $y = -\frac{1}{9}x + 14$

C) $y = \frac{1}{9}x - 14$

D) $y = \frac{1}{9}x + 14$

## #29

ID: 7038b587

Vivian bought party hats and cupcakes for $\$71$. Each package of party hats cost $\$3$, and each cupcake cost $\$1$. If Vivian bought $10$ packages of party hats, how many cupcakes did she buy?

## #30

ID: 4acd05cd

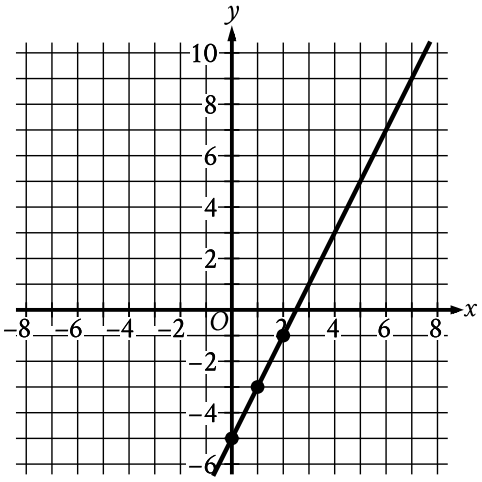


The graph shows the linear relationship between $x$ and $y$. Which table gives three values of $x$ and their corresponding values of $y$ for this relationship?

A)

| $x$ | $y$ |
|---|---|
| 0 | 0 |
| 1 | -7 |
| 2 | -9 |

B)

| $x$ | $y$ |
|---|---|
| 0 | 0 |
| 1 | -3 |
| 2 | -1 |

C)

| $x$ | $y$ |
|---|---|
| 0 | -5 |
| 1 | -7 |
| 2 | -9 |

D)

| $x$ | $y$ |
|---|---|
| 0 | -5 |
| 1 | -3 |
| 2 | -1 |

## #31

ID: b2de69bd

| x | y |
|---|---|
| 1 | 5 |
| 2 | 7 |
| 3 | 9 |
| 4 | 11 |

The table above shows some pairs of x values and y values. Which of the following equations could represent the relationship between x and y ?

A) $y = 2x + 3$

B) $y = 3x - 2$

C) $y = 4x - 1$

D) $y = 5x$

## #32

ID: 5518885d

The equation $x + y = 1{,}440$ represents the number of minutes of daylight (between sunrise and sunset), $x$, and the number of minutes of non-daylight, $y$, on a particular day in Oak Park, Illinois. If this day has $670$ minutes of daylight, how many minutes of non-daylight does it have?

A) $670$

B) $770$

C) $1{,}373$

D) $1{,}440$

## #33

ID: 2d0e13a6

Line $k$ is defined by $y = \frac{1}{4}x + 1$. Line $j$ is parallel to line $k$ in the *xy*-plane. What is the slope of $j$?

## #34

ID: c8e0f511

For a camping trip a group bought $x$ one-liter bottles of water and $y$ three-liter bottles of water, for a total of $240$ liters of water. Which equation represents this situation?

A) $x + 3y = 240$

B) $x + y = 240$

C) $3x + 3y = 240$

D) $3x + y = 240$

## #35

ID: 029c2dc2

A teacher is creating an assignment worth $70$ points. The assignment will consist of questions worth $1$ point and questions worth $3$ points. Which equation represents this situation, where $x$ represents the number of $1$-point questions and $y$ represents the number of $3$-point questions?

A) $4xy = 70$

B) $4(x + y) = 70$

C) $3x + y = 70$

D) $x + 3y = 70$

## #36

ID: c5479c1a

A shipment consists of $5$-pound boxes and $10$-pound boxes with a total weight of $220$ pounds. There are $13$ $10$-pound boxes in the shipment. How many $5$-pound boxes are in the shipment?

A) $5$

B) $10$

C) $13$

D) $18$

## #37

ID: 1efd8202

$$y = 70x + 8$$

Which table gives three values of $x$ and their corresponding values of $y$ for the given equation?

A)

| $x$ | $y$ |
|---|---|
| 0 | 8 |
| 2 | 148 |
| 4 | 288 |

B)

| $x$ | $y$ |
|---|---|
| 0 | 70 |
| 2 | 78 |
| 4 | 86 |

C)

| $x$ | $y$ |
|---|---|
| 0 | 70 |
| 2 | 140 |
| 4 | 280 |

D)

| $x$ | $y$ |
|---|---|
| 0 | 8 |
| 2 | 132 |
| 4 | 272 |

## #38

ID: ed856e9c

What is the *y*-intercept of the graph of $y = 34x + 81$ in the *xy*-plane?

A) $(0, 81)$

B) $(0, 34)$

C) $(0, -34)$

D) $(0, -81)$

## #39

ID: b9839f9e

$$F = 2.50x + 7.00y$$

In the equation above, F represents the total amount of money, in dollars, a food truck charges for x drinks and y salads. The price, in dollars, of each drink is the same, and the price, in dollars, of each salad is the same. Which of the following is the best interpretation for the number 7.00 in this context?

A) The price, in dollars, of one drink

B) The price, in dollars, of one salad

C) The number of drinks bought during the day

D) The number of salads bought during the day

## #40

ID: 1fe778dc

A line in the *xy*-plane has a slope of $-\frac{1}{2}$ and passes through the point $(0, 3)$. Which equation represents this line?

A) $y = -\frac{1}{2}x - 3$

B) $y = -\frac{1}{2}x + 3$

C) $y = \frac{1}{2}x - 3$

D) $y = \frac{1}{2}x + 3$

## #41

ID: 174885f8

Jay walks at a speed of $3$ miles per hour and runs at a speed of $5$ miles per hour. He walks for $w$ hours and runs for $r$ hours for a combined total of $14$ miles. Which equation represents this situation?

A) $3w + 5r = 14$

B) $\frac{1}{3}w + \frac{1}{5}r = 14$

C) $\frac{1}{3}w + \frac{1}{5}r = 112$

D) $3w + 5r = 112$

## #42

ID: f40552a9

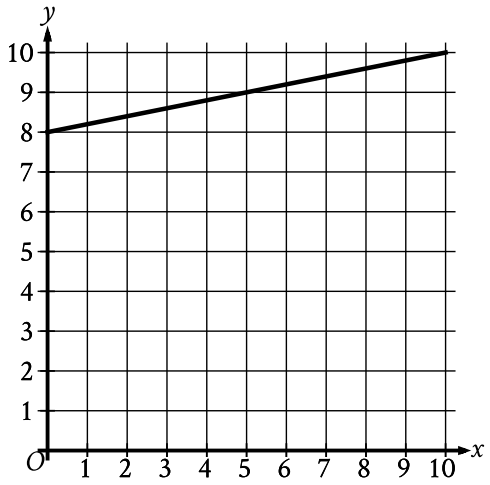


What is the *y*-intercept of the line graphed?

A) $(0, -8)$

B) $(0, -\frac{1}{8})$

C) $(0, 0)$

D) $(0, 8)$

## #43

ID: 12ae3452

The equation $46 = 2a + 2b$ gives the relationship between the side lengths $a$ and $b$ of a certain parallelogram. If $a = 9$, what is the value of $b$?

## #44

ID: 39571c77

Naomi bought both rabbit snails and nerite snails for a total of $\$52$. Each rabbit snail costs $\$8$ and each nerite snail costs $\$6$. If Naomi bought $2$ nerite snails, how many rabbit snails did she buy?

A) $5$

B) $12$

C) $14$

D) $50$

## #45

ID: 768b2425

Last week, an interior designer earned a total of $\$1{,}258$ from consulting for $x$ hours and drawing up plans for $y$ hours. The equation $68x + 85y = 1{,}258$ represents this situation. Which of the following is the best interpretation of $68$ in this context?

A) The interior designer earned $\$68$ per hour consulting last week.

B) The interior designer worked $68$ hours drawing up plans last week.

C) The interior designer earned $\$68$ per hour drawing up plans last week.

D) The interior designer worked $68$ hours consulting last week.

## #46

ID: 8b2a2a63

The *y*-intercept of the graph of $y = -6x - 32$ in the *xy*-plane is $(0, y)$. What is the value of $y$?

## #47

ID: 8a1544f1

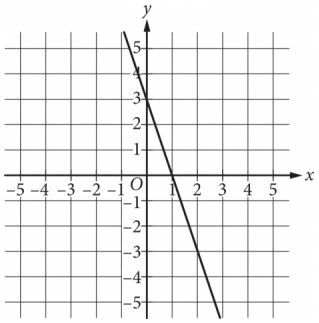


What is the equation of the line shown in the xy-plane above?

A) $y = 3x - 3$

B) $y = -3x + 3$

C) $y = \frac{1}{3}x - 3$

D) $y = -\frac{1}{3}x + 3$

## #48

ID: 535fa6e6

Davio bought some potatoes and celery. The potatoes cost $\$0.69$ per pound, and the celery cost $\$0.99$ per pound. If Davio spent $\$5.34$ in total and bought twice as many pounds of celery as pounds of potatoes, how many pounds of celery did Davio buy?

A) $2$

B) $2.5$

C) $2.67$

D) $4$